Name _____

Magic Circus Fun

Help Rudy solve the following:

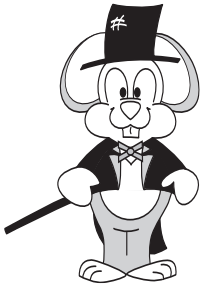

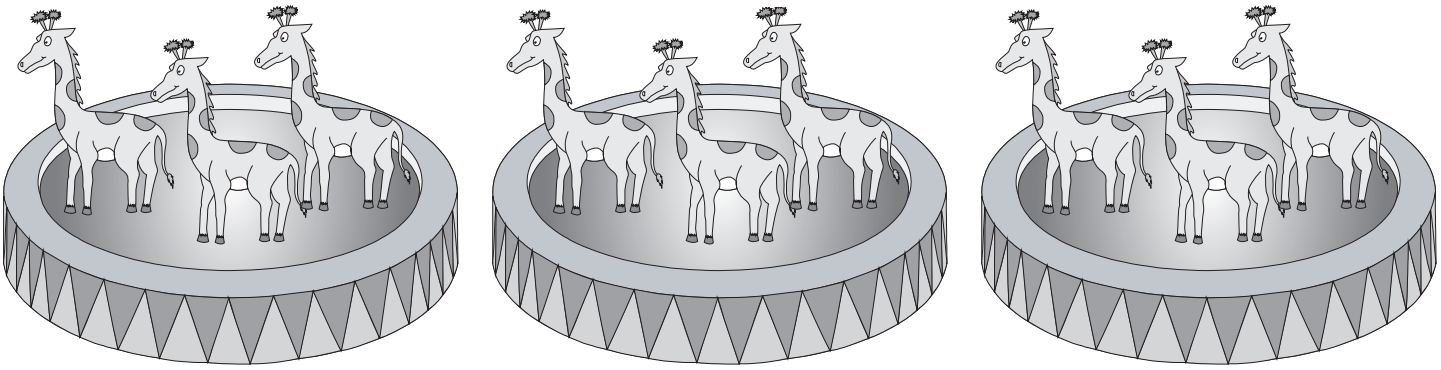

There are ___ giraffes in each ring.
How many giraffes in total?

____ x ____ = ____

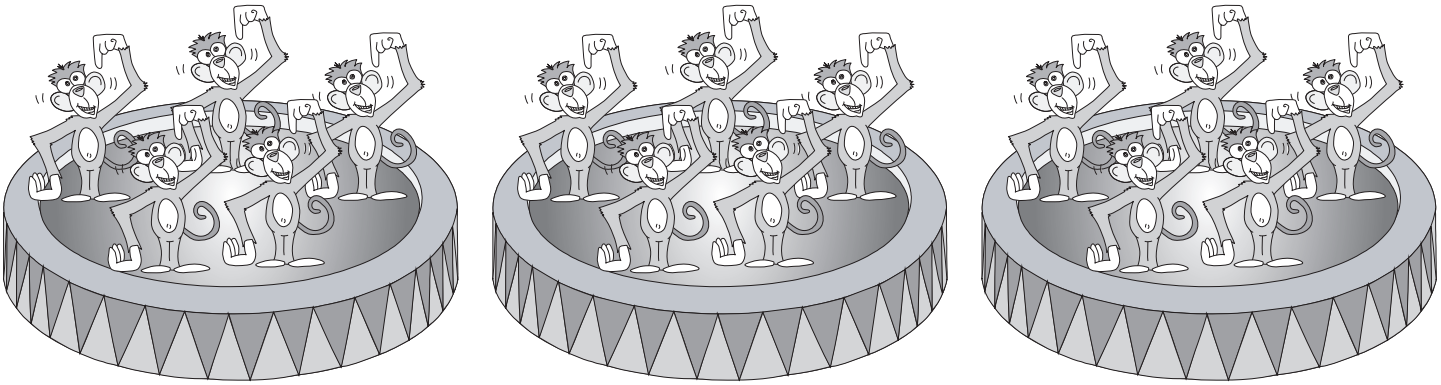

There are ___ monkeys in each ring.
How many monkeys in total?

____ x ____ = ____

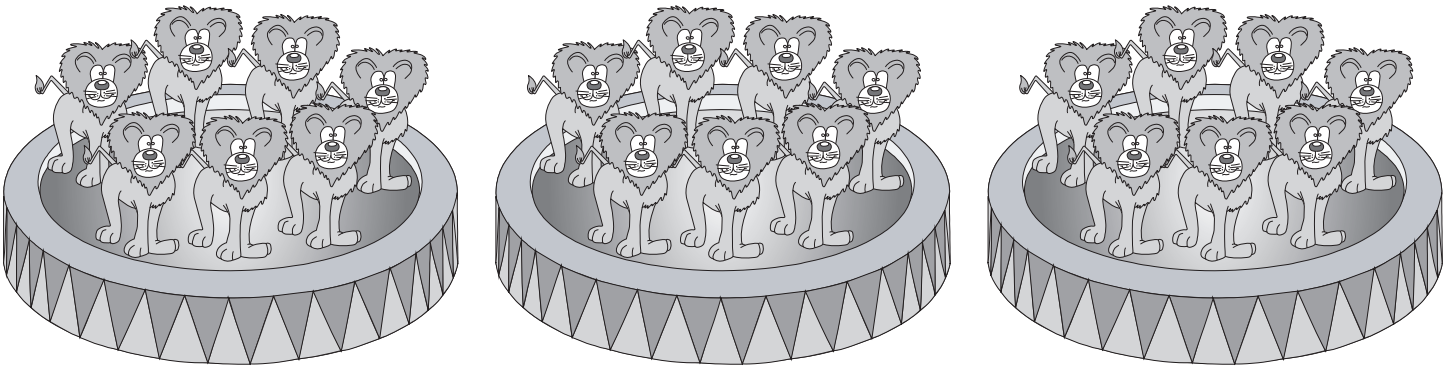

There are ___ lions in each ring.
How many lions in total?

____ x ____ = ____